# Orangutan Measuring

How many cubes tall are the orangutans? Use your cubes to measure how tall the orangutans are. Write the number of cubes in the correct box.

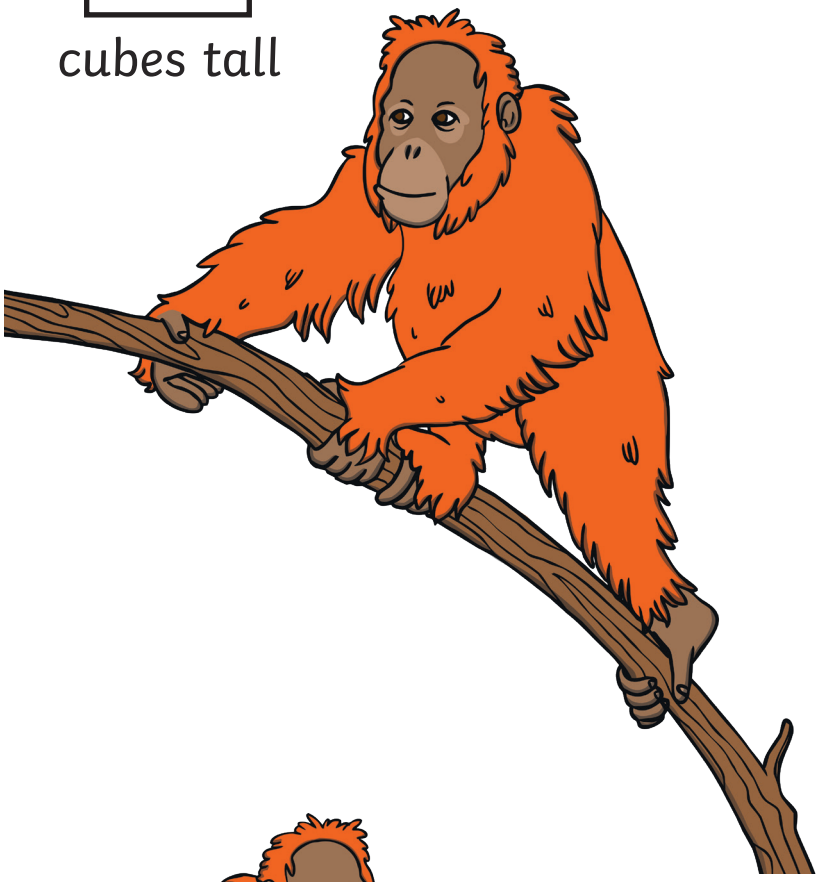

cubes tall

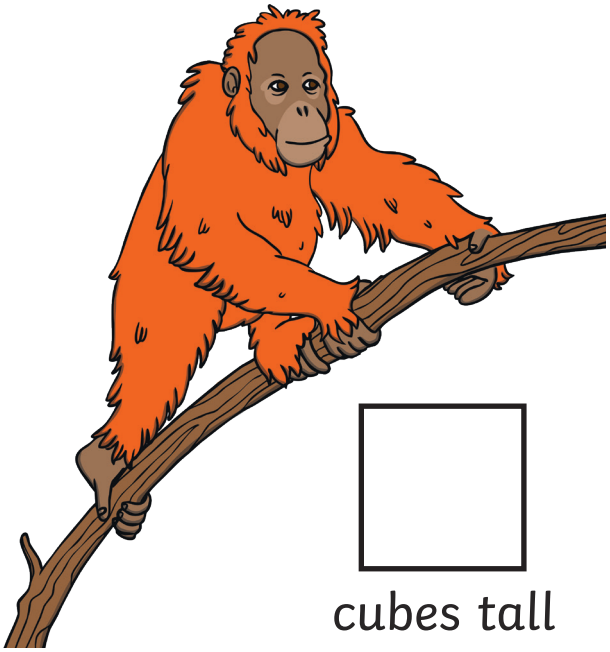

cubes tall

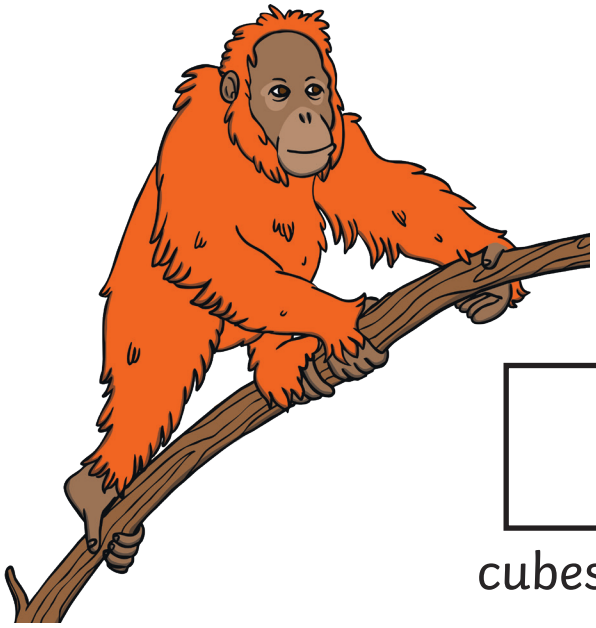

cubes tall

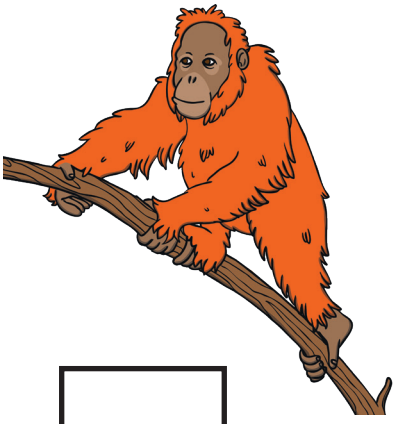

cubes tall



twinkl.co.uk

# Jaguar Measuring

How many cubes tall are the jaguars? Use your cubes to measure how tall the jaguars are. Write the number of cubes in the correct box.

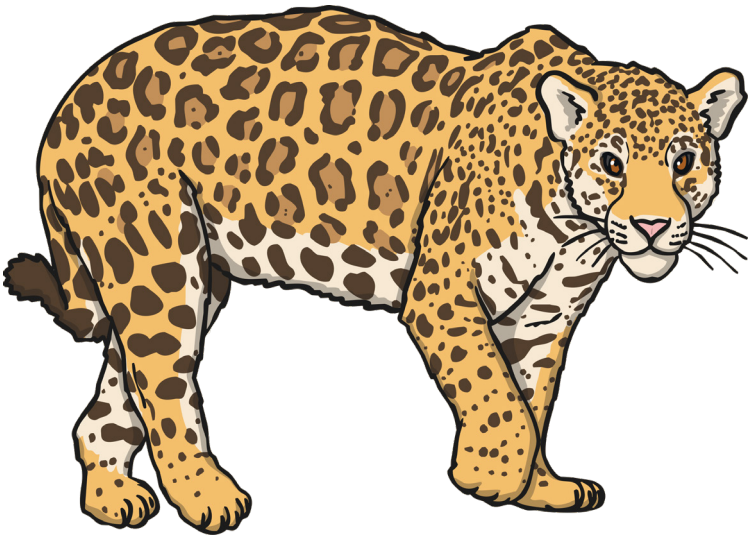

cubes tall

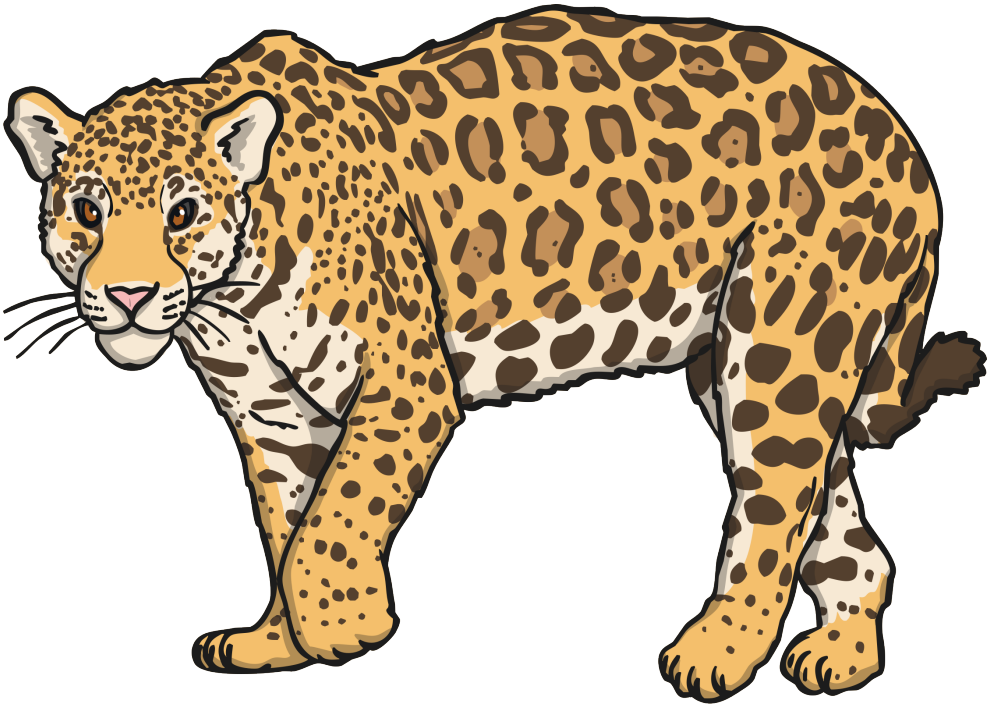

cubes tall

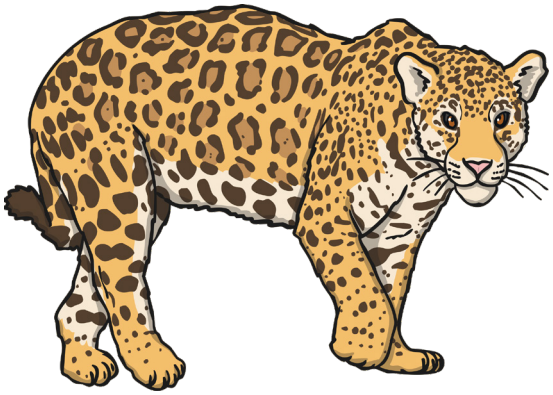

cubes tall



twinkl.co.uk

# Sloth Measuring

How many cubes tall are the sloths? Use your cubes to measure how tall the sloths are. Write the number of cubes in the correct box.

☐ cubes tall

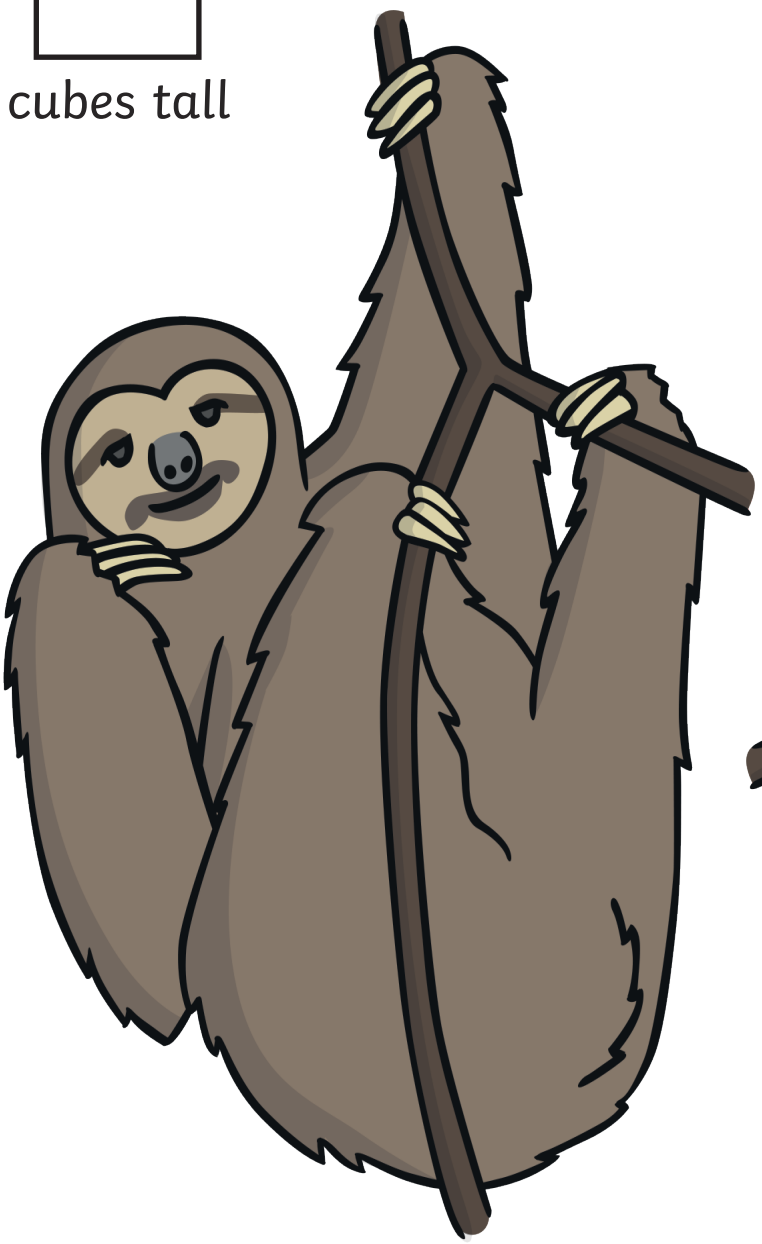

☐ cubes tall

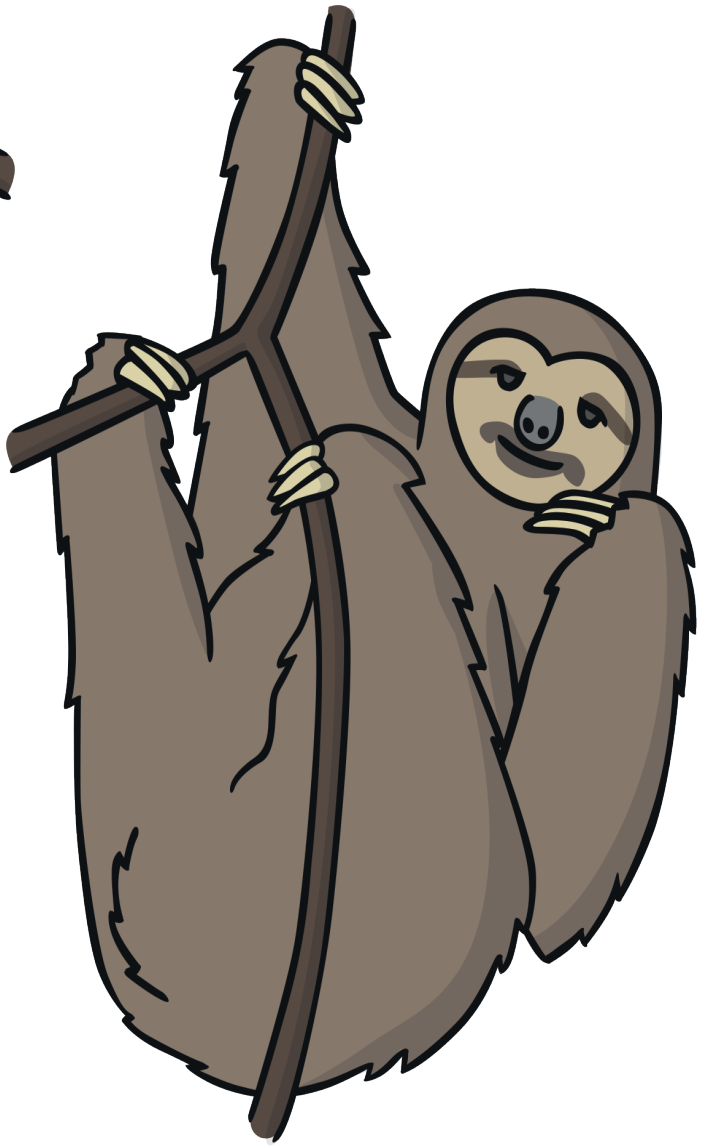



twinkl.co.uk

# Toucan Measuring

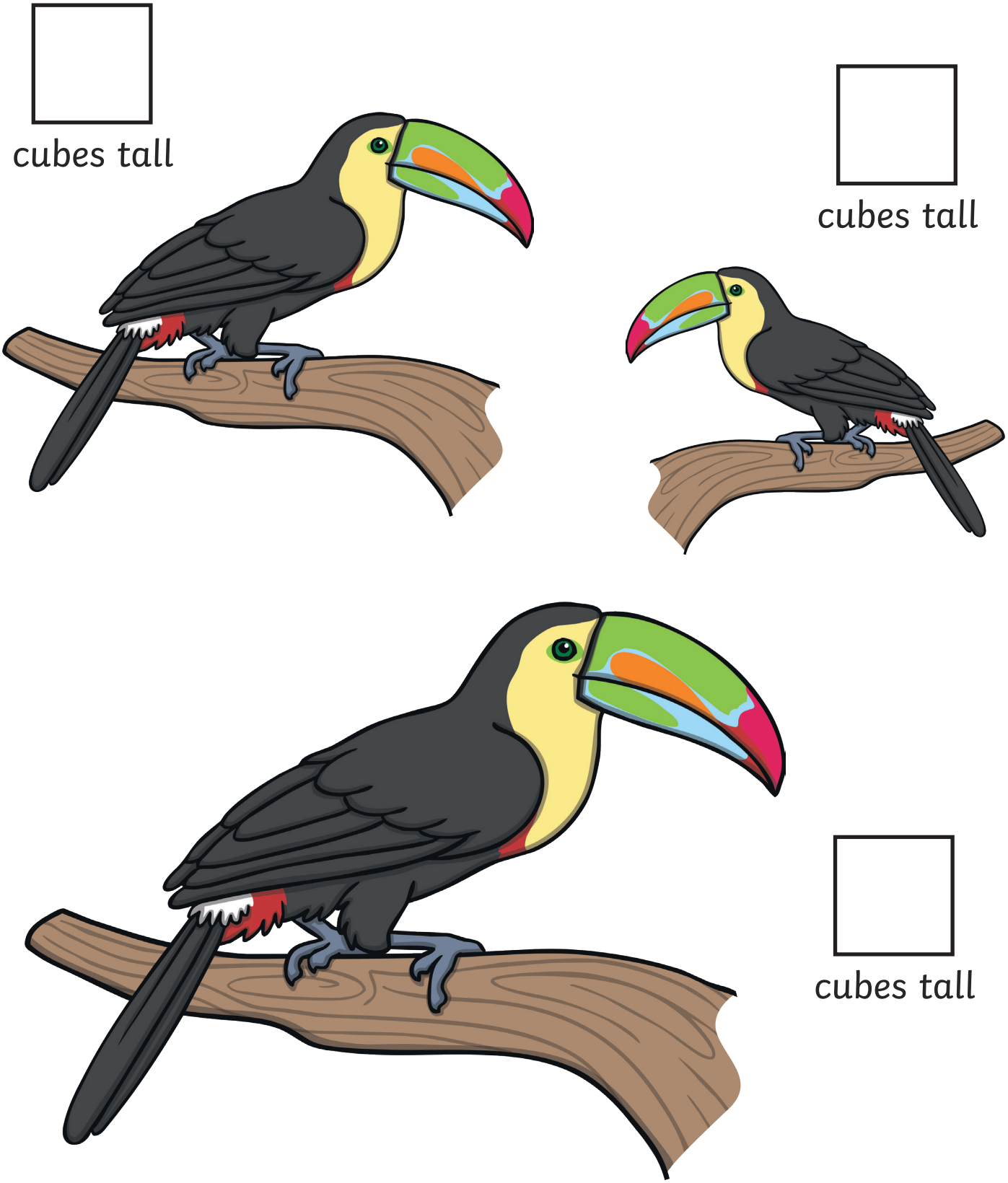

How many cubes tall are the toucans? Use your cubes to measure how tall the toucans are. Write the number of cubes in the correct box.

twinkl.co.uk